CANADIAN PONY CLUB

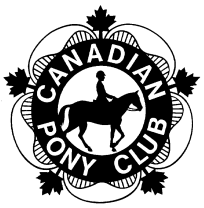

D LEVEL WRITTEN/ORAL
Spring 2015

References: MH Manual of Horsemanship – 13th Ed. (2003)
USD USPC Manual of Horsemanship D Level

Total Marks 50 Pass 33 (65%)

Part A: Circle the best answer: **10 Marks**

1. One tool used to groom your horse is: USD 169-167

   a. body brush b. bit c. hay

2. Before mounting, you should always: MH 15

   a. pet your pony b. check your girth c. run up your stirrups

3. The front of the saddle is called: USD 248

   a. cantle b. pommel c. seat

4. When leading your horse you should use: USD 249

   a. his mane b. rope around his neck c. halter and lead

5. A good treat for a pony is: USD 186

   a. a bucket of oats b. an apple c. chocolate bar

6. A piece of tack used to keep the saddle in place. USD 267

   a. stirrup leather b. girth c. reins

7. Horses are measured in: USD 235

   a. feet b. hands c. cm

8. A white mark in the middle of the horse's forehead is called: USD 233

   a. snip b. strip c. star

9. Straw makes a good: USD 176

a. bedding b. feed c. treat

10. When tying your horse, always use a: USD 144

a. quick release knot b. chain c. slip not

Part B: True or False: **5 Marks**

Circle the correct answer.

1. Knees are found on the back legs. T F
USD 231

2. The most important food for a horse is oats. T F
USD 187 MH 158

3. Shavings make a good bed for your horse. T F
USD 176

4. Sugar is a good treat for a pony. T F
USD 186-187

5. You should always run up your stirrups and loosen your girth after you dismount. T F
USD 26

Part C: Can you name two? **10 Marks**

1. Name 2 parts of the horse's front leg.

._____ _____
USD 231

2. Name 2 good treats for your pony.

._____ _____
USD 186

3. Name 2 colours of horses or ponies.

._____ _____
USD 232 MH 393-394

4. Name 2 things in a grooming kit.

._____ _____
USD 169-170 MH 200-202

5. Name 2 good foods for a horse or pony but not treats.

_____ _____

USD 185-186

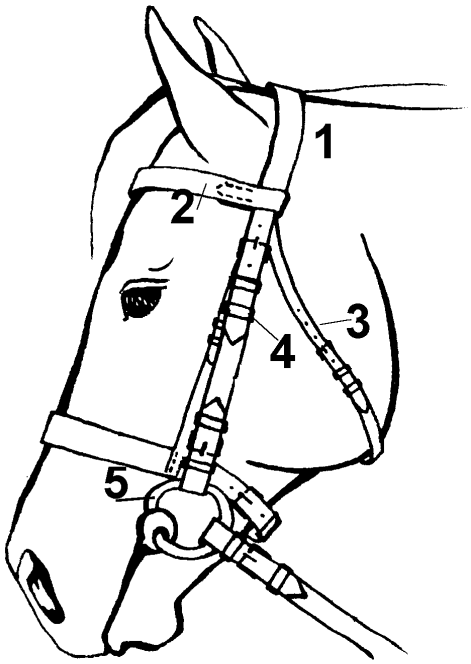

Part D: Bridle Parts – name the numbered parts: 5 Marks

USD 249 MH 295

1._____

2._____

3._____

4._____

5._____

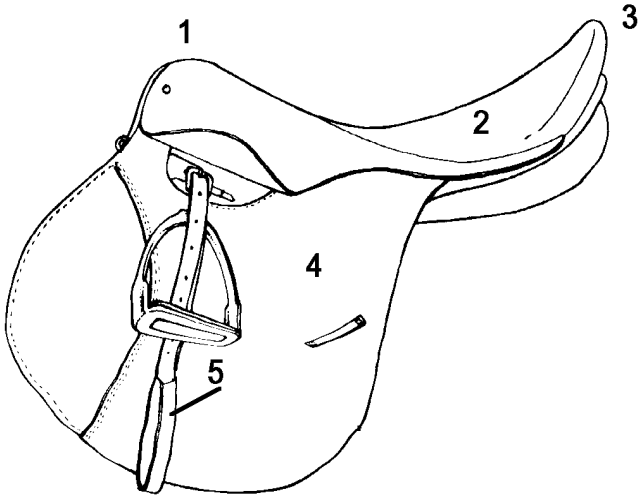

Part E: Parts of the saddle: 5 Marks

1. Name the numbered parts.

USD 248 MH 275

1._____

2._____

3._____

4._____

5._____

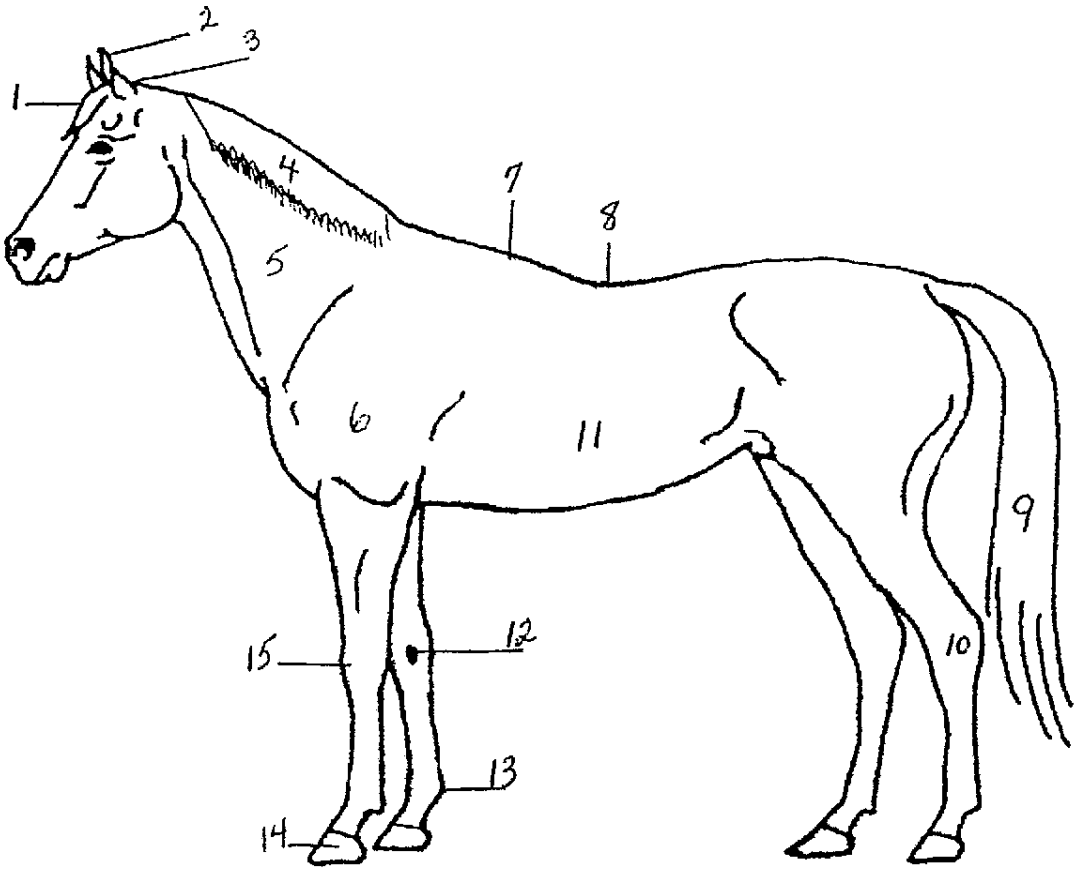

PART F: Parts of the Horse **15 Marks**

USD 231 MH inside front cover 2005/inside back cover 1997

1.	8.
2.	9.
3.	10.
4.	11.
5.	12.
6.	13.
7.	14.
	15.